WALT: Can I calculate the area of regular shapes?

1)

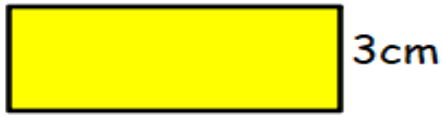

2)

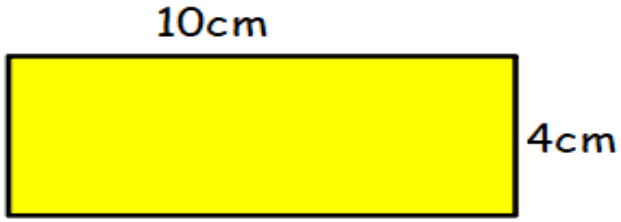

3)

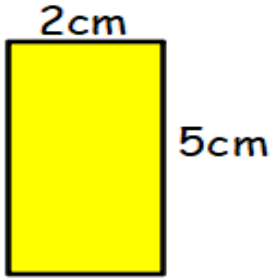

4)

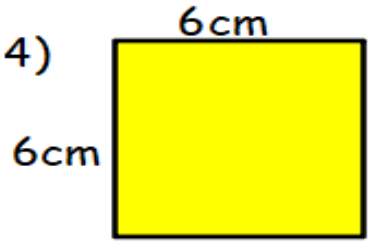

5)

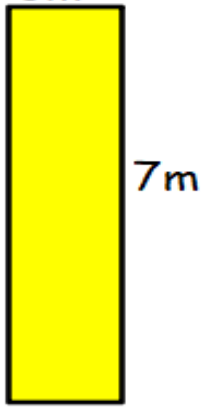

6)

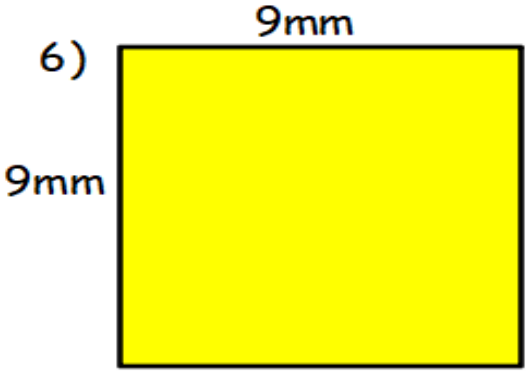

7)

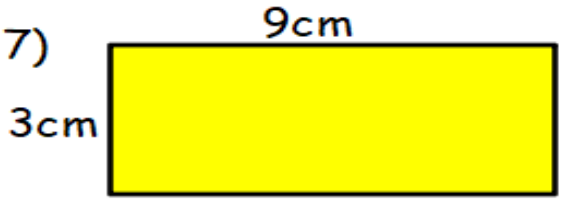

8)

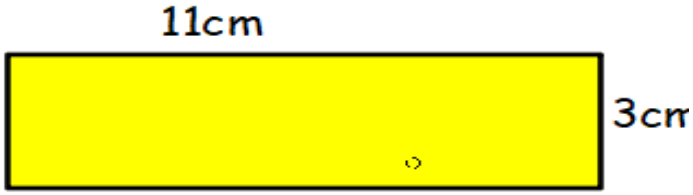

Think carefully about multiplying these 2, use column multiplication to help you.

9)

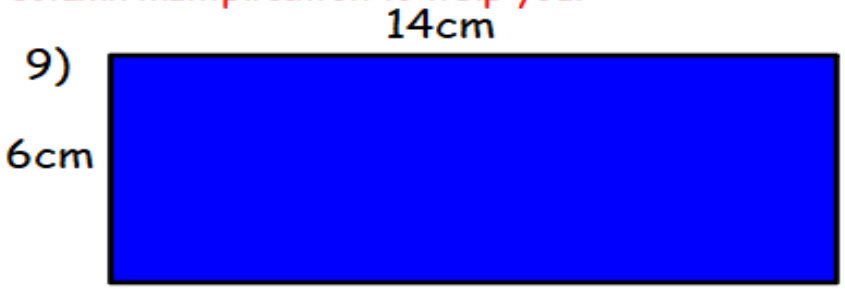

10)

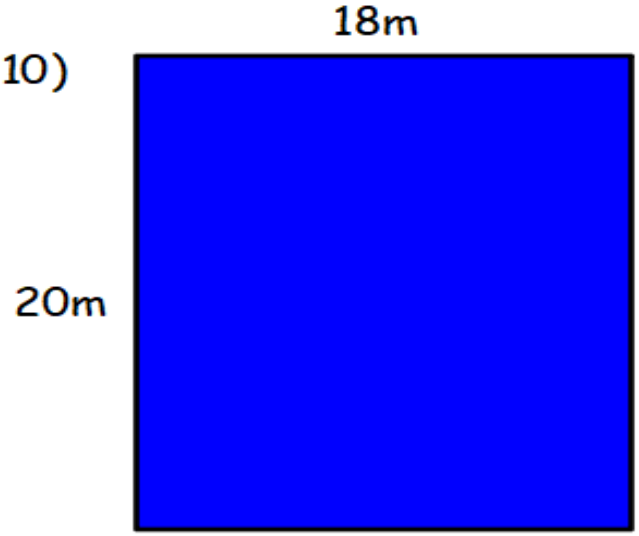